Tell the Time: Writing the Time

Write the time shown on each clock.

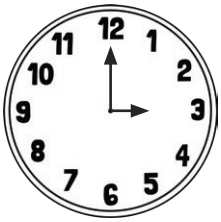

_____

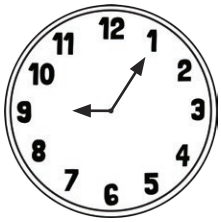

_____

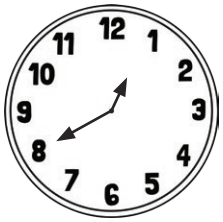

_____

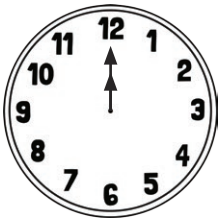

_____

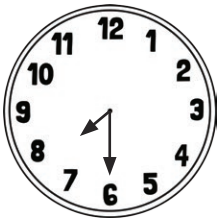

_____

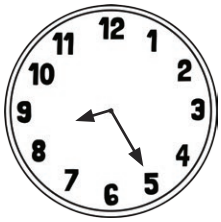

_____

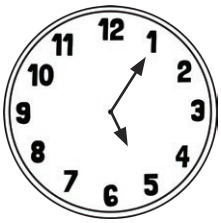

_____

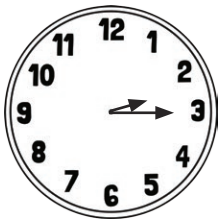

_____

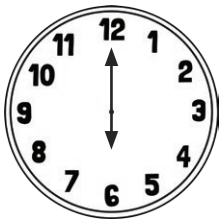

_____

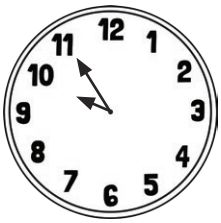

_____

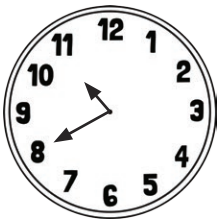

_____

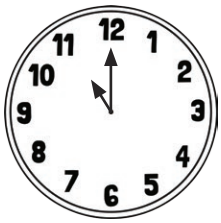

_____

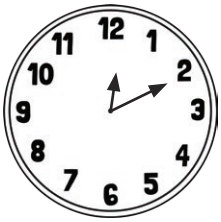

_____

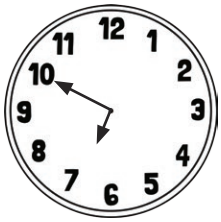

_____

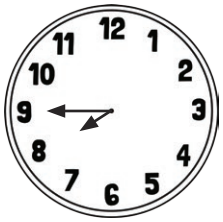

_____

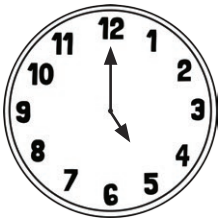

_____

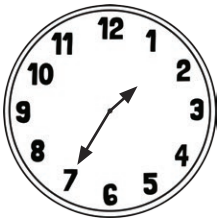

_____

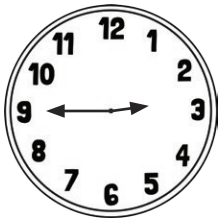

_____

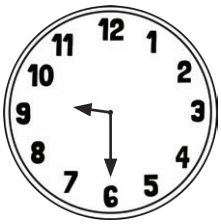

_____

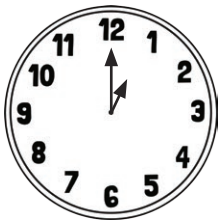

_____

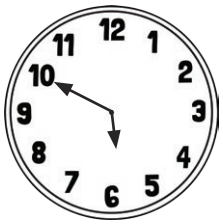

_____

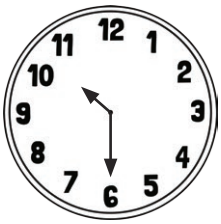

_____

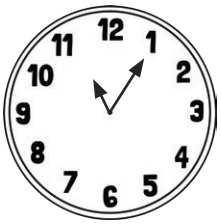

_____

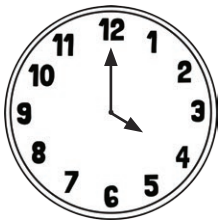

_____

visit twinkl.com

Tell the Time: Drawing the Time

Draw the time on each clock.

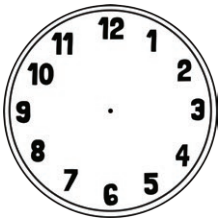

9 o'clock

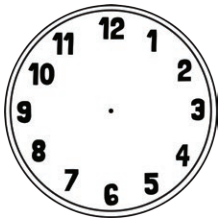

half past 3

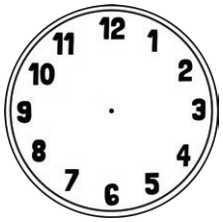

10 to 5

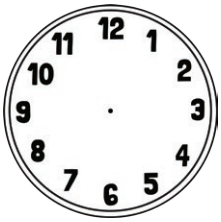

25 past 4

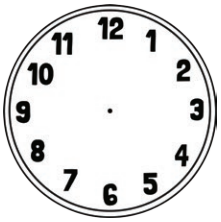

quarter past 2

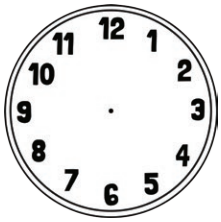

half past 12

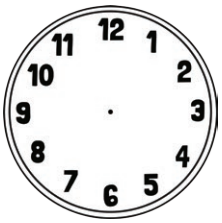

20 to 11

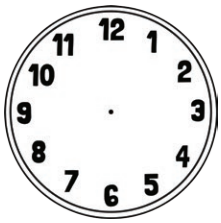

3 o'clock

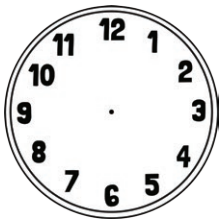

half past 9

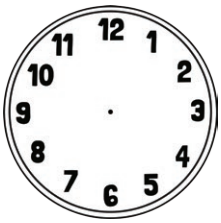

25 to 5

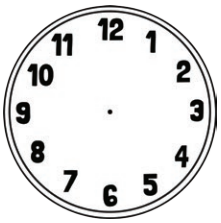

quarter to 1

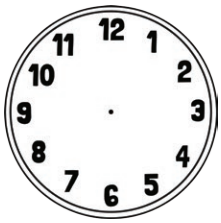

10 to 7

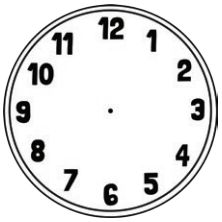

quarter to 8

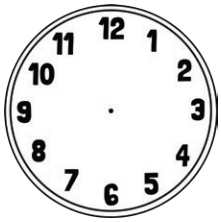

10 o'clock

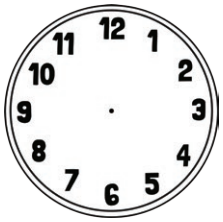

half past 6

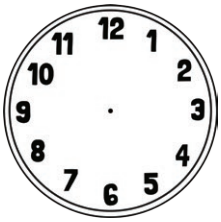

25 to 1

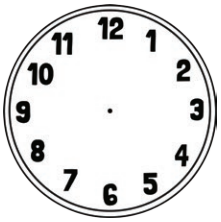

half past 7

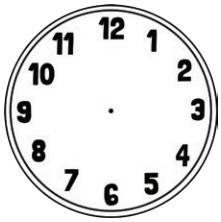

quarter past 8

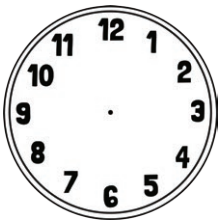

20 to 10

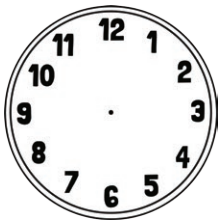

20 past 12

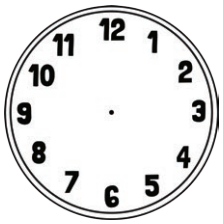

25 past 11

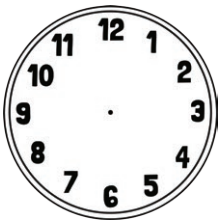

10 to 4

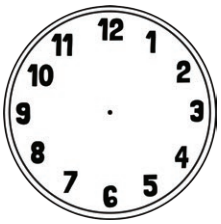

half past 6

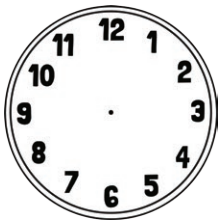

2 o'clock

visit twinkl.com

Tell the Time: Writing the Time
Answers

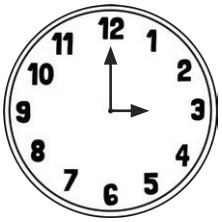

3 o'clock

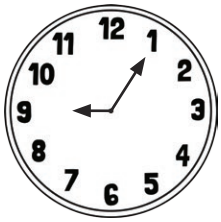

5 past 9

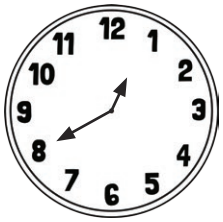

20 to 1

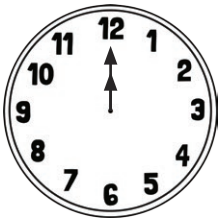

12 o'clock

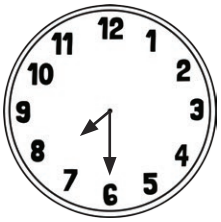

half past 7

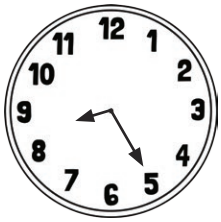

25 past 8

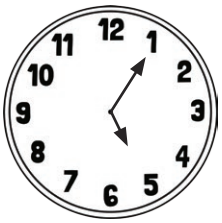

5 past 5

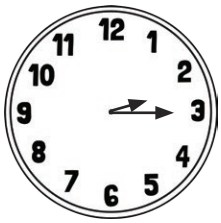

quarter past 2

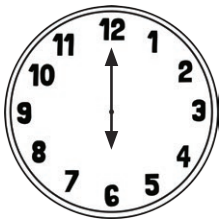

6 o'clock

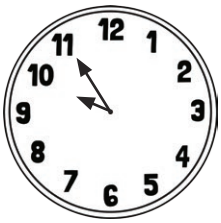

5 to 10

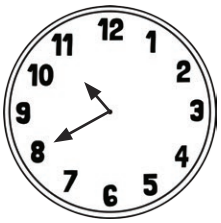

20 to 11

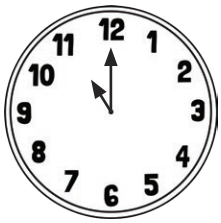

11 o'clock

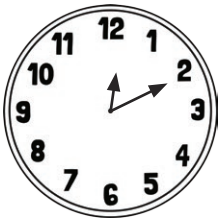

10 past 12

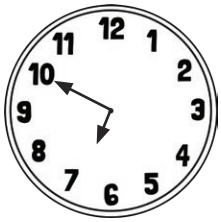

10 to 7

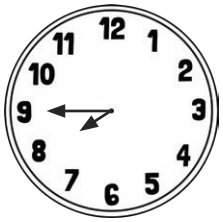

quarter to 8

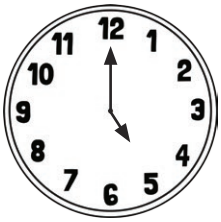

5 o'clock

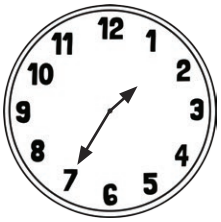

25 to 2

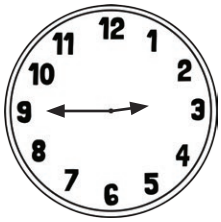

quarter to 3

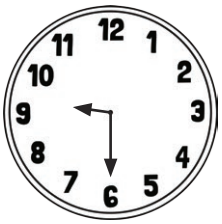

half past 9

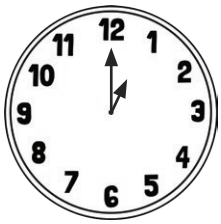

1 o'clock

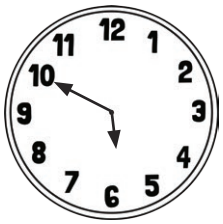

10 to 6

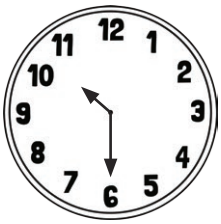

half past 10

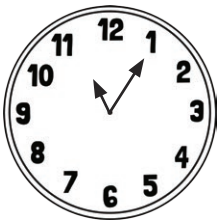

5 past 11

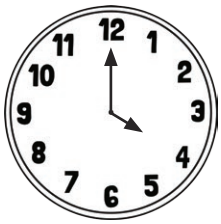

4 o'clock

Tell the Time: Drawing the Time
Answers

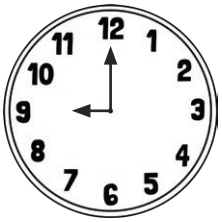
9 o'clock

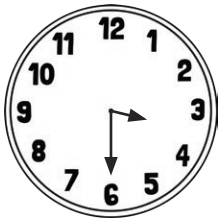
half past 3

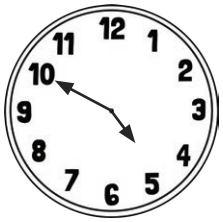
10 to 5

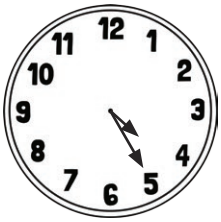
25 past 4

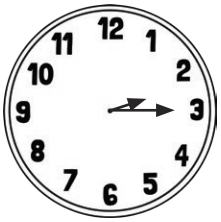
quarter past 2

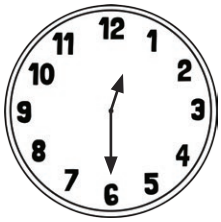
half past 12

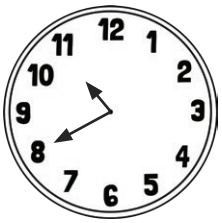
20 to 11

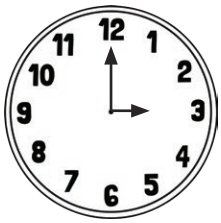
3 o'clock

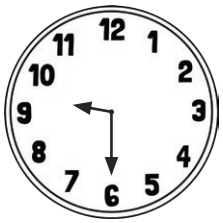
half past 9

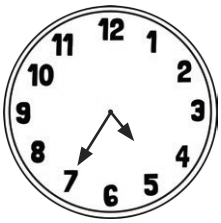
25 to 5

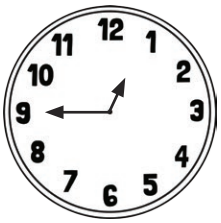
quarter to 1

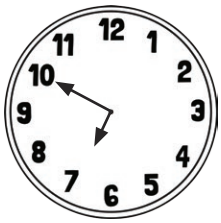
10 to 7

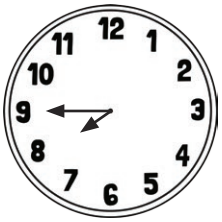
quarter to 8

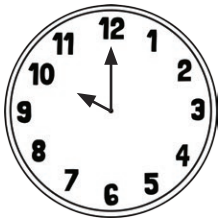
10 o'clock

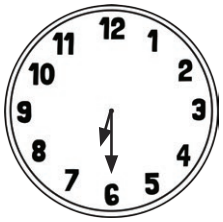
half past 6

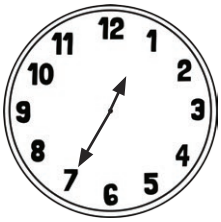
25 to 1

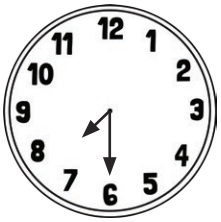
half past 7

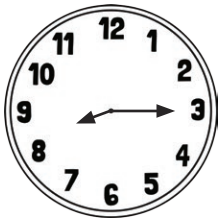
quarter past 8

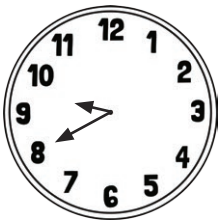
20 to 10

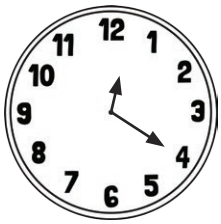
20 past 12

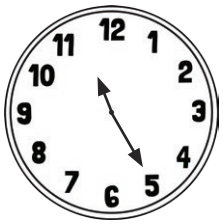
25 past 11

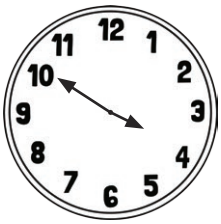
10 to 4

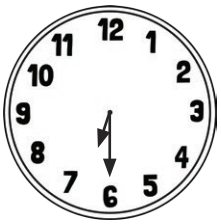
half past 6

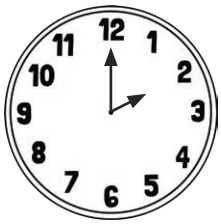
2 o'clock