Making a Kilogram

I can measure weight using standard units.

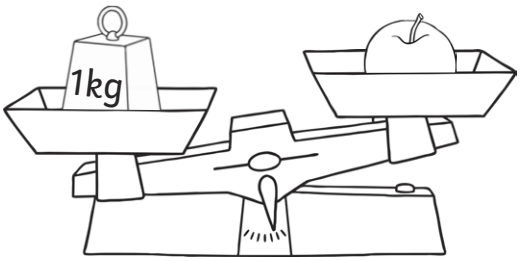

How many of these objects will it take to make 1 kilogram?

Object	Estimate	Result
Apples 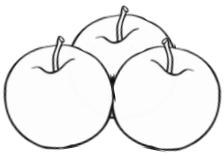		
Books 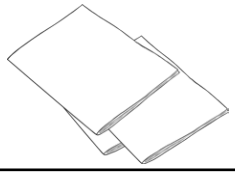		
Potatoes 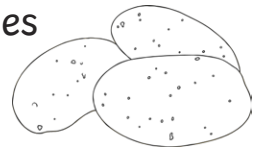		
Shoes 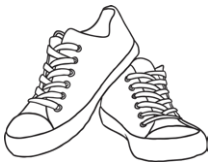		
Tins 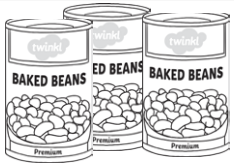		